




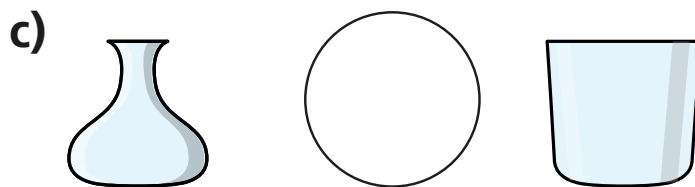
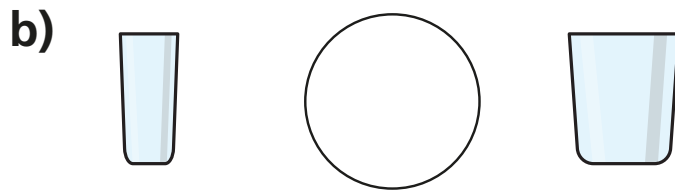
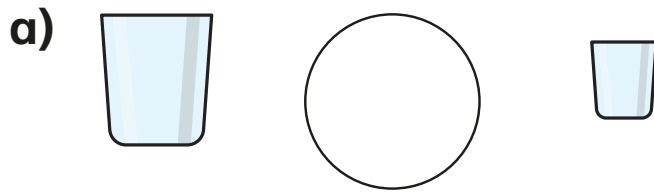


Compare capacity

- I** How many glasses of water will fit in each jug?
Match the jugs to the glasses.



- 2 Write $<$, $>$ or $=$ to compare the capacity of the containers.






- 3 8 glasses of water fill 1 jug.

3 jugs of water fill 1 bucket.

Which group of containers holds more water?

Tick your answer.

☐☐☐